9

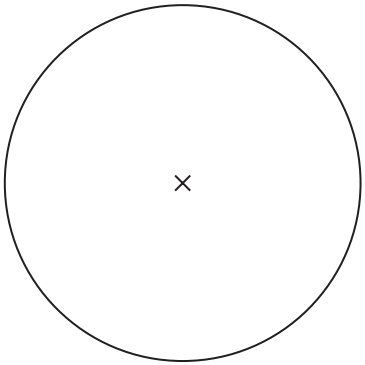

(a) On the circle below, draw a radius.

(1)

(b)

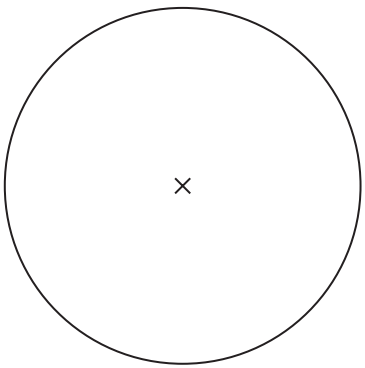

On the circle below, draw a chord.

(1)

(c)

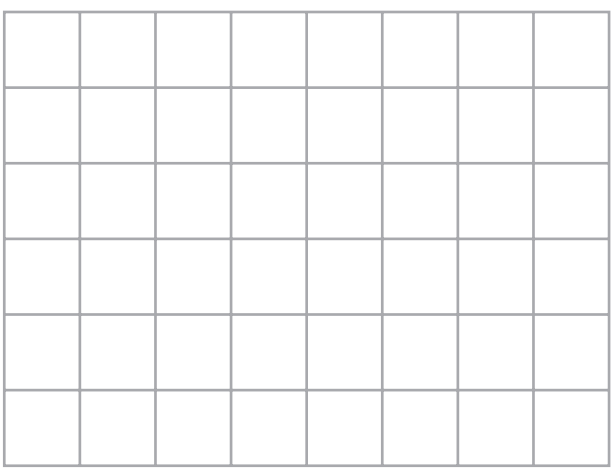

On the grid below, draw a trapezium.

(1)